Drawing and Adding Fractions #4 Name_____

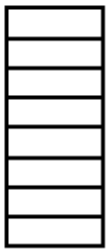

Shade one half of the figure to the right. How many eighths did you shade? _____

One half = $\frac{1}{\square}$ = $\frac{\square}{8}$

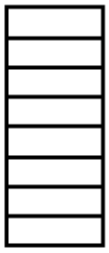

Shade one eighth of the figure to the right. How many eighths did you shade? _____

One eighth= $\frac{1}{\square}$

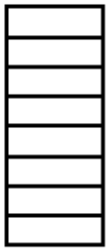

Shade one half plus one eighth of the figure to the right. How many eighths did you shade? _____

$\frac{1}{2} + \frac{1}{8} = \frac{\square}{8}$

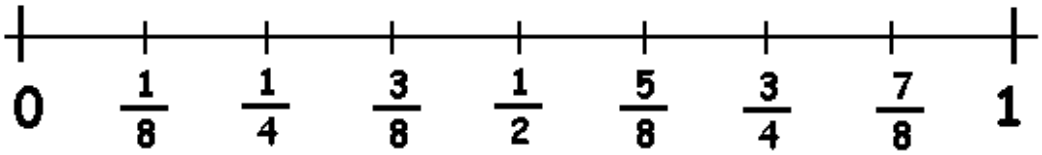

Draw a point on the number line below representing the number one half. Label that point "A."

Draw a point on the number line below representing the number one eighth. Label that point "B."

Draw a point on the number line below representing the sum of one half plus one eighth. Label that point "C."

EnchantedLearning.com

Drawing and Adding Fractions #4 Worksheet Answers

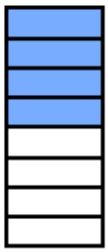

Shade one half of the figure to the right. How many eighths did you shade? __4__

One half $= \frac{1}{2} = \frac{4}{8}$

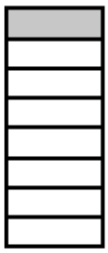

Shade one eighth of the figure to the right. How many eighths did you shade? __1__

One eighth $= \frac{1}{8}$

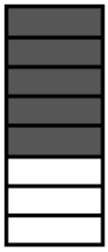

Shade one half plus one eighth of the figure to the right. How many eighths did you shade? __5__

$\frac{1}{2} + \frac{1}{8} = \frac{5}{8}$

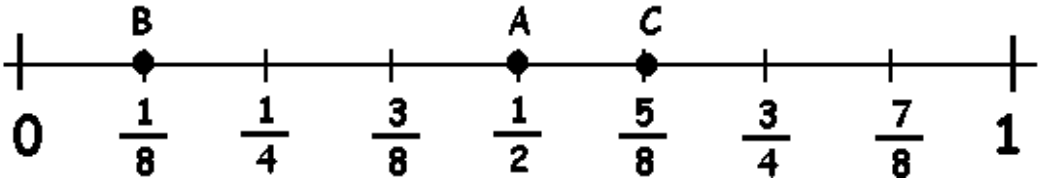

Draw a point on the number line below representing the number one half. Label that point "A."

Draw a point on the number line below representing the number one eighth. Label that point "B."

Draw a point on the number line below representing the sum of one half plus one eighth. Label that point "C."

EnchantedLearning.com